







Mathlete Training Centre
WMI 2022 GRADE KA

1.

5	•	◆	
4	•	◆	
8	•	◆	


①  ②  ③ 

2.

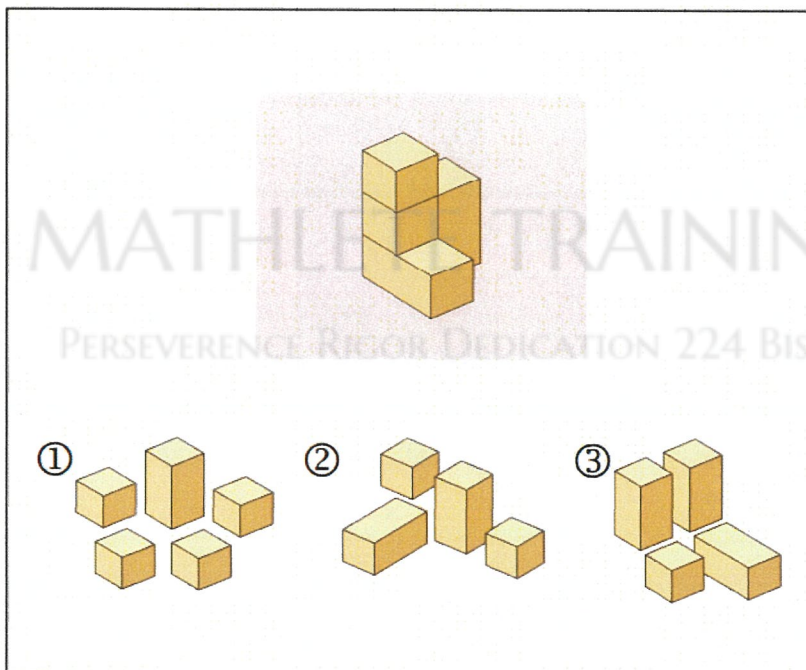
3	2	4	4
5		?	

① 8 ② 6 ③ 9


3.










4.




5.

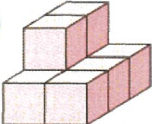
$2 + 3 =$ 

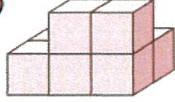
$6 -$  $= 2$


①  $= 5$ ②  $= 5$ ③  $= 4$
 $= 8$  $= 4$  $= 4$

6.



① 

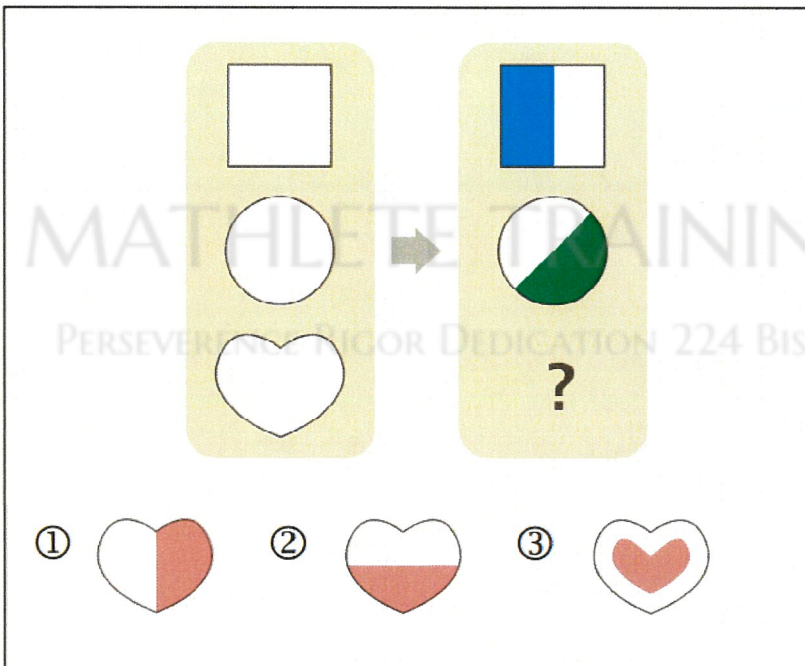
② 

③ 

7.



8.



9.

4 9

2 5

3

?

① 3 ② 5 ③ 6


10.

?

>

① ② ③




11.






○ = ?

① 8 ② 10 ③ 11

12.

			?
---	---	---	---

①  ②  ③ 

13.

$\star = ?$ $\blacktriangle = ?$

① $\star = 10$ ② $\star = 12$ ③ $\star = 10$
 $\blacktriangle = 16$ $\blacktriangle = 16$ $\blacktriangle = 20$

14.

① $\star \star$
 $\star \star$

② $\triangle \triangle$
 $\triangle \triangle$

③ \star \sim
 \times \triangle

15.

1 =  2 =  3 =  4 = 

①  ②  ③ 